MATEMATİK

20.04.2020 Pazartesi

Geometrik Şekillerle Örüntü

Örüntü Nesnelerin şekillerin belirli bir kurala göre sıralanmasıdır.

1.

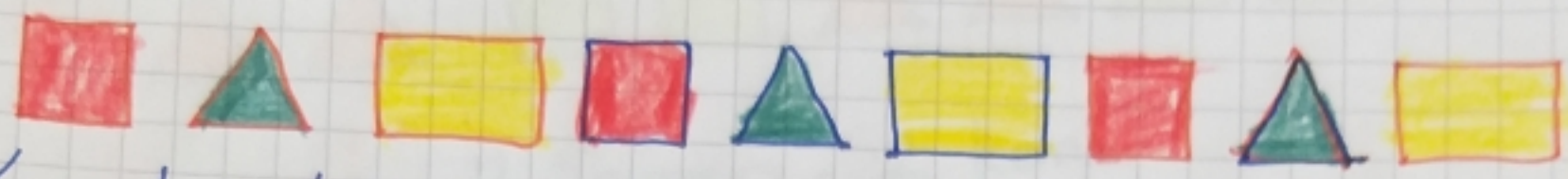

Örnek =

Kural = 1 kare, 1 üçgen, 1 dikdörtgen.

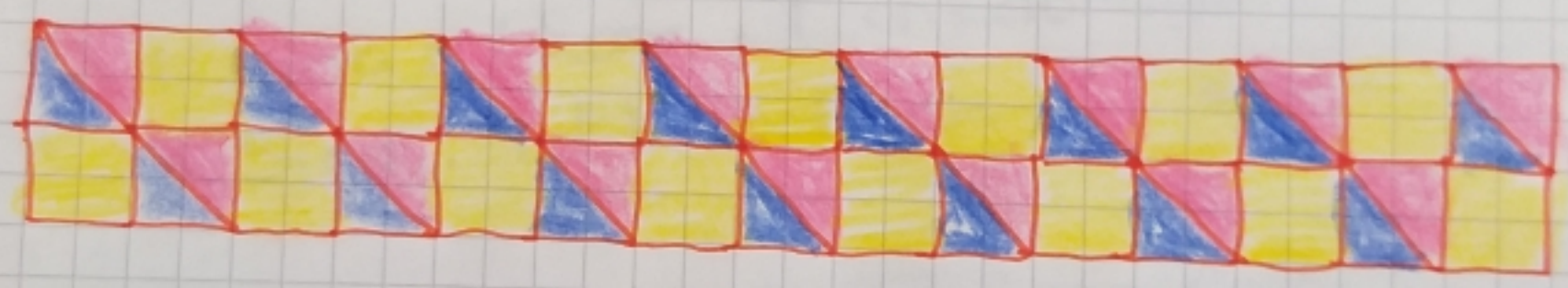

Kaplama örüntüleri =

Kaplama örüntüleri arasında hiç boşluk olmaz.

1. ETKİNLİK

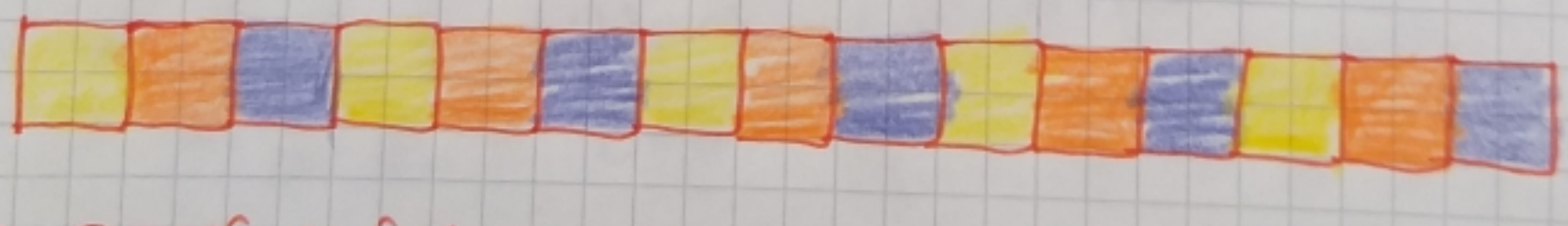

2. ETKİNLİK

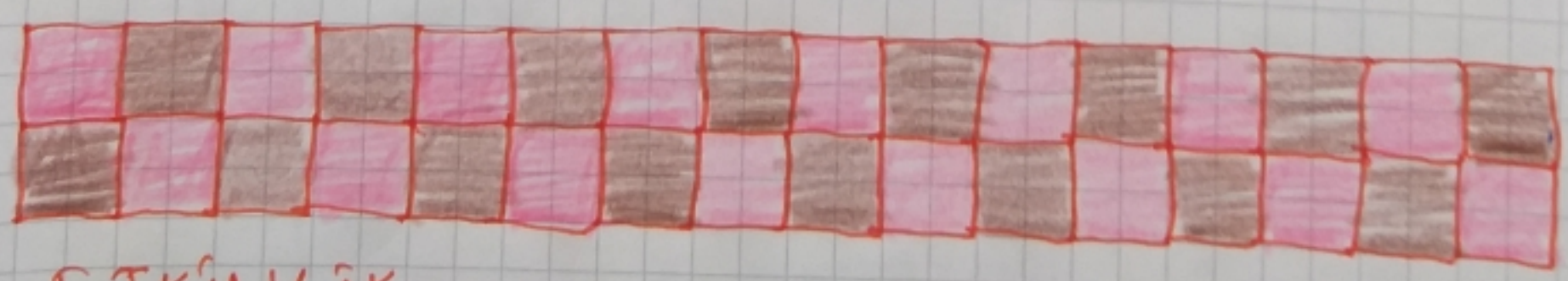

3. ETKİNLİK.

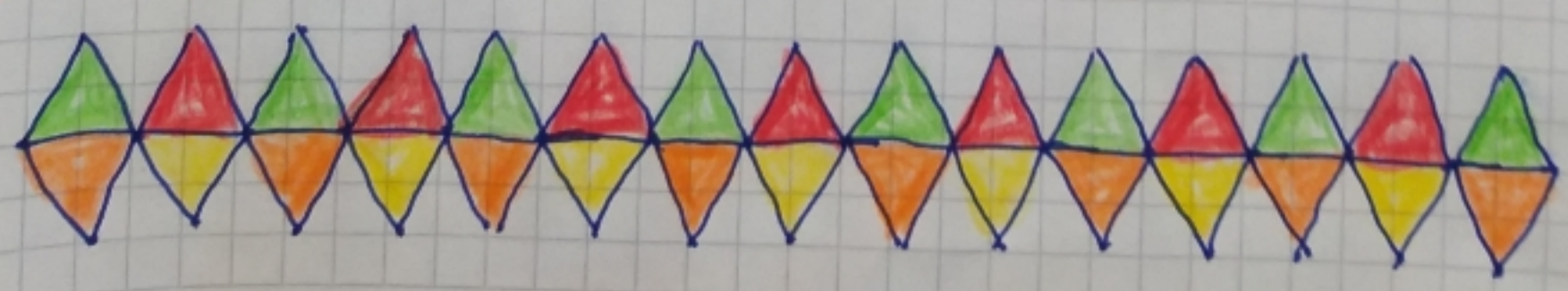

ÖRNEKLER

① -

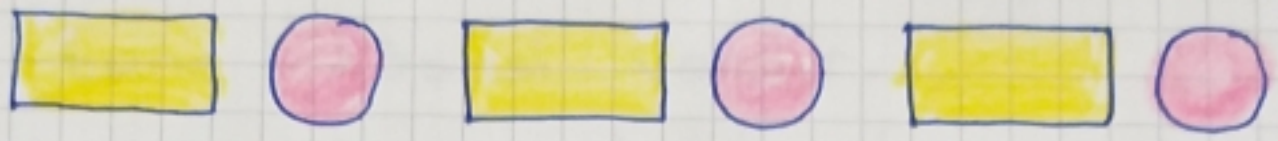

Kural: 1 dikdörtgen, 1 daire.

②

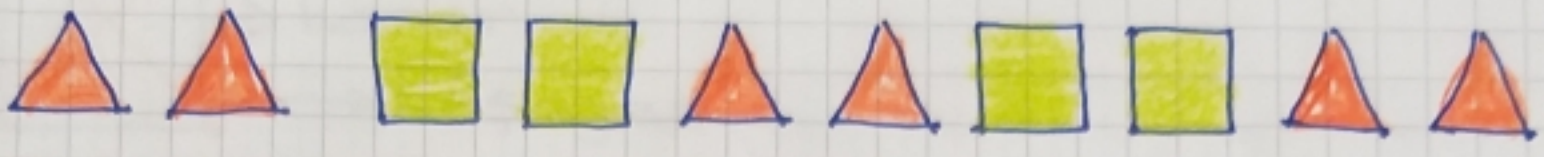

Kural = 2 üçgen, 2 kare

③

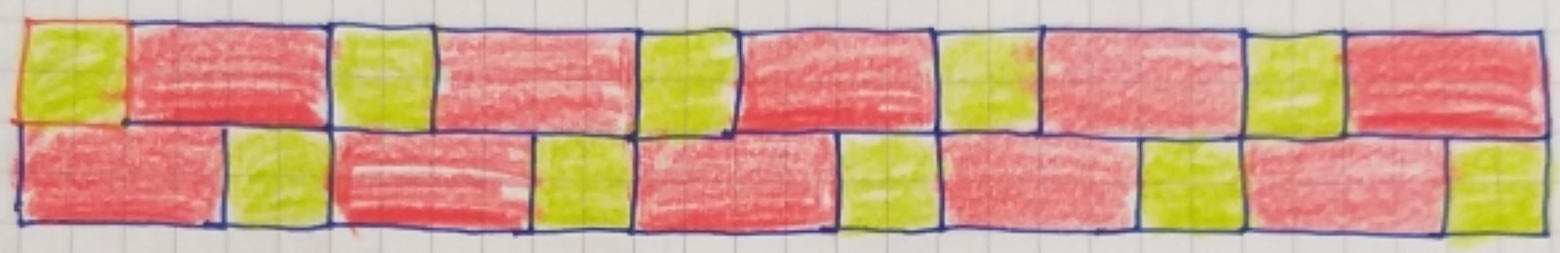

Kaplama örüntüsü
1. sıra: 1 kare, 1 dikdörtgen.
2. Sıra: 1 dikdörtgen, 1 kare.

NOT: İsteyen öğrenciler geometrik şekilleri kullanarak daha farklı örüntüler yapabilir.