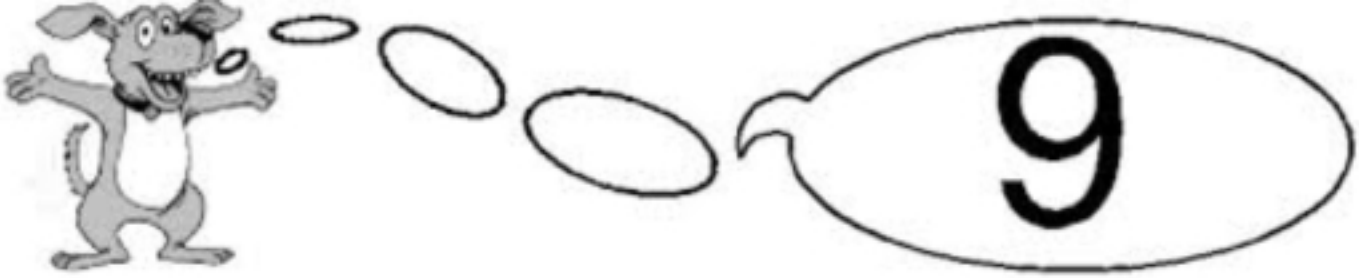

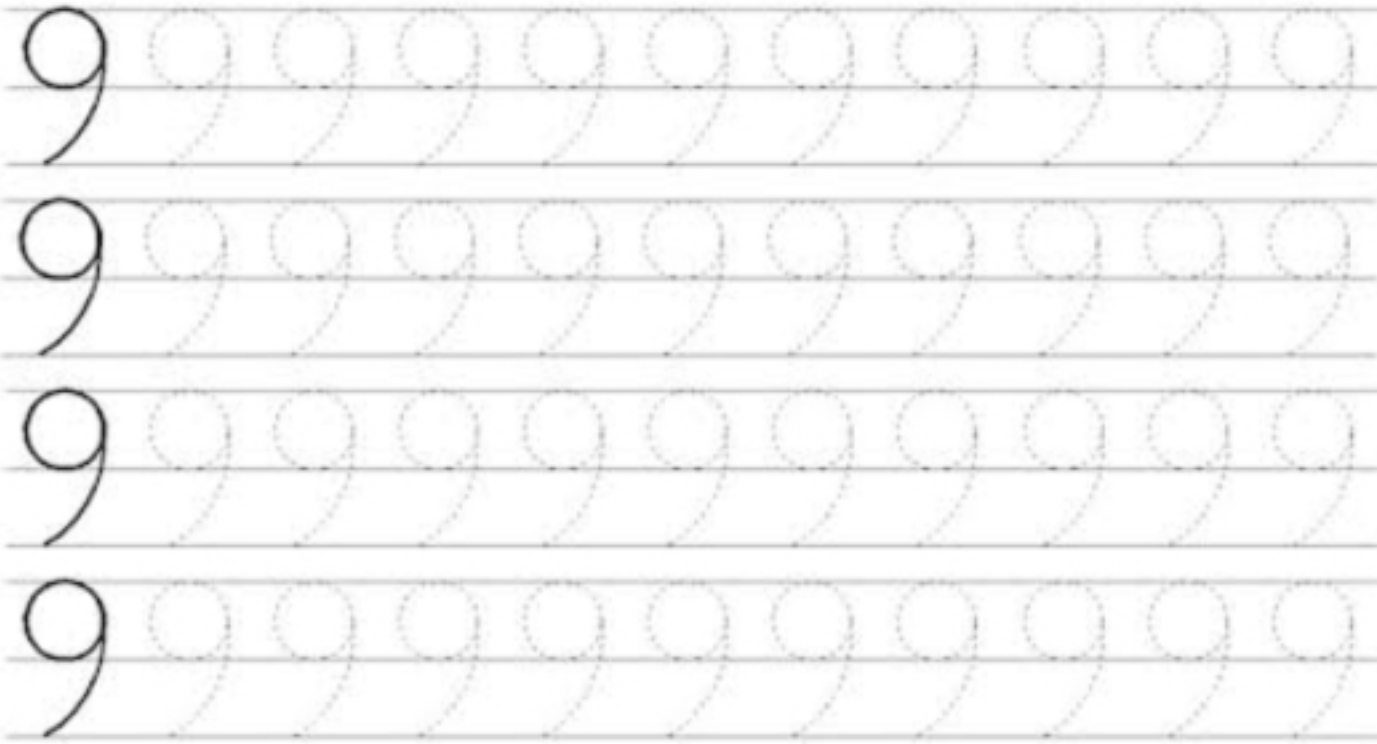

Yukarıda yazan sayı kadar daireyi boya...

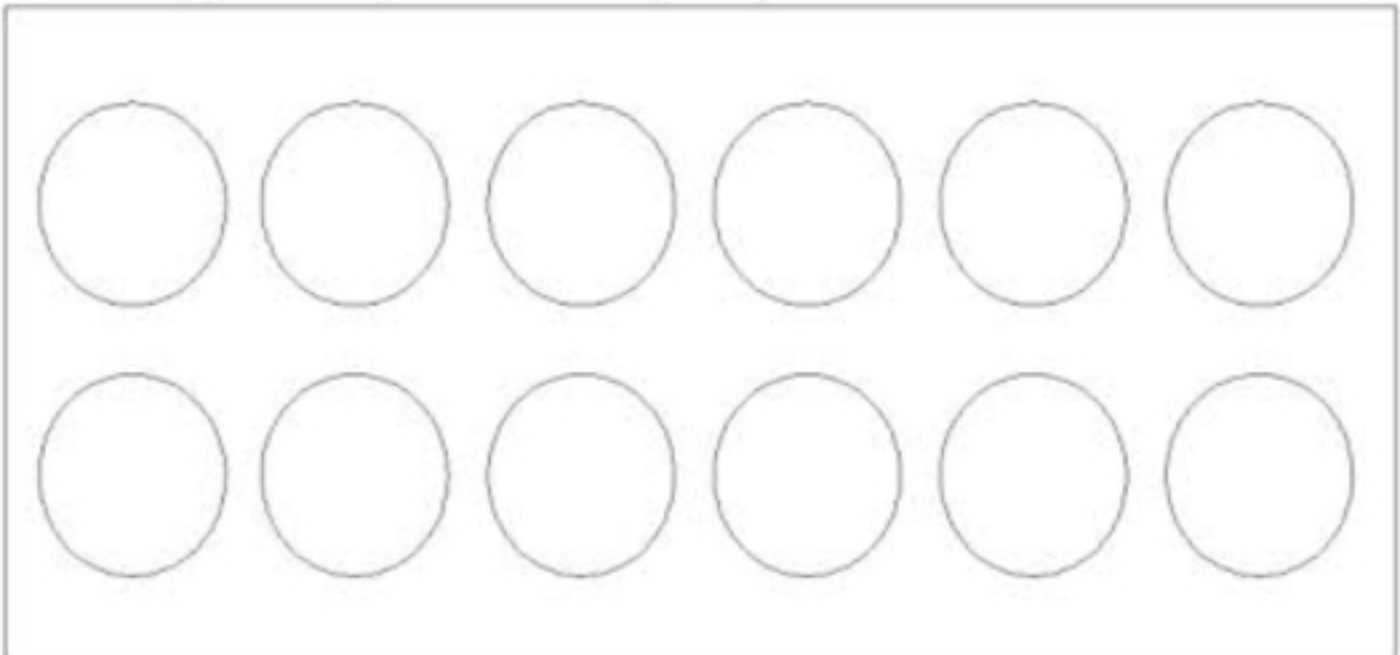

Aşağıda kaç adet yaprak vardır. Sayınız ve boyayınız.

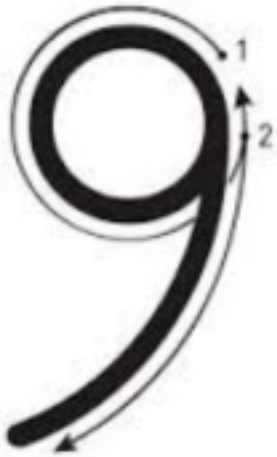

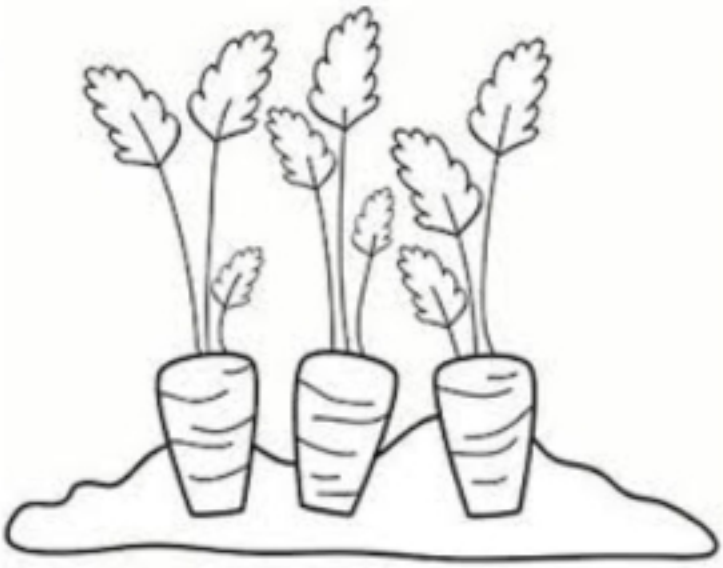

9 rakamlarını kesik çizgilerden geçerek tamamlayınız

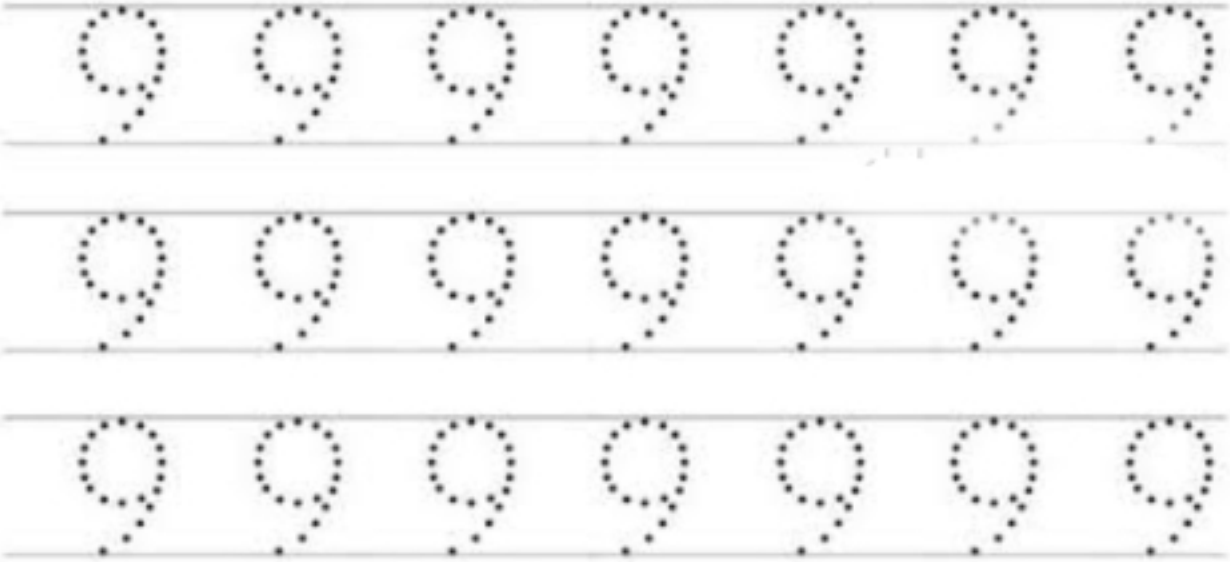

Bu sıraya ise siz 9 rakamı yazın.

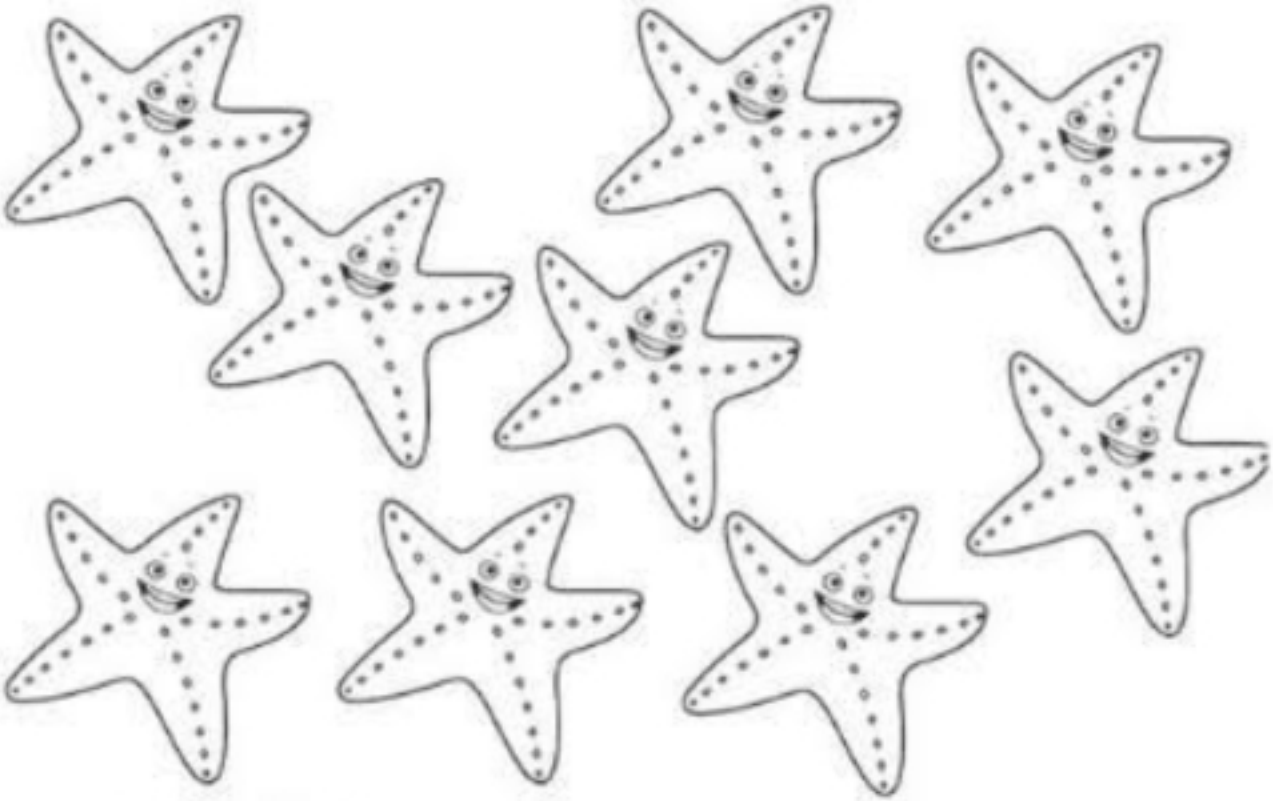

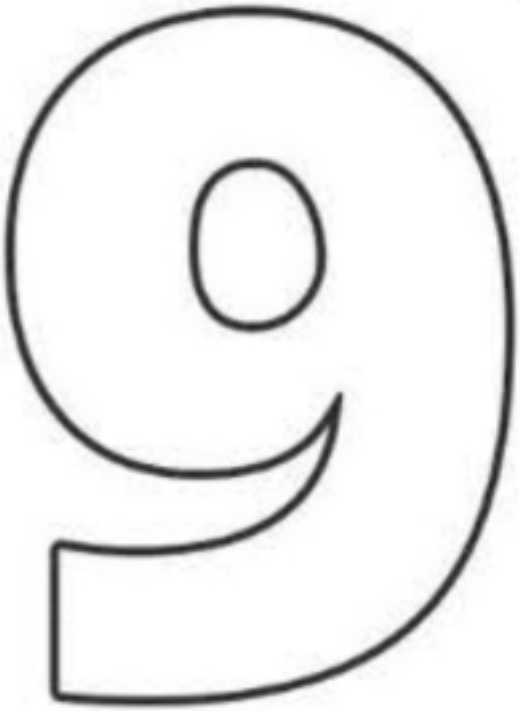
9

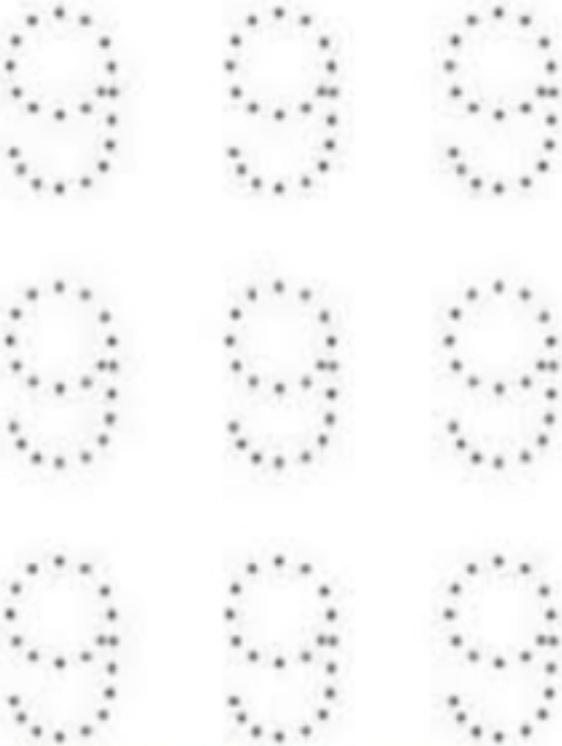