ÖRÜNTÜLER - 2

1-Noktalı yere hangi örüntü gelmelidir?

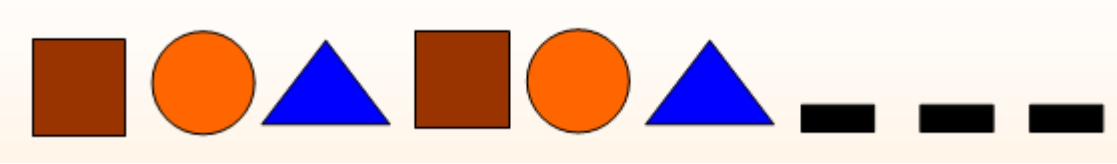

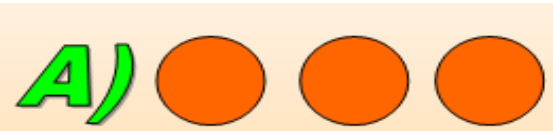

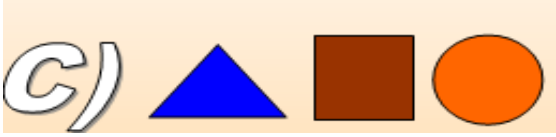

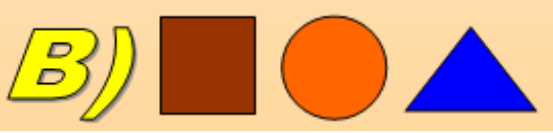

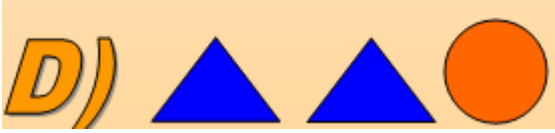

2-Noktalı yere hangi örüntü gelmelidir?

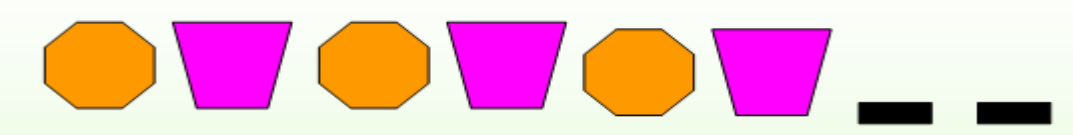

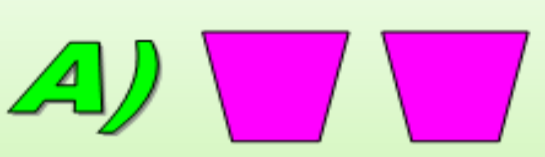

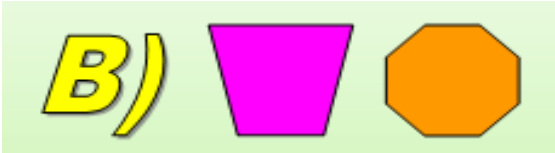

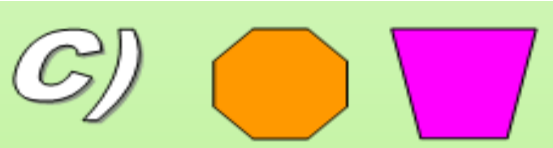

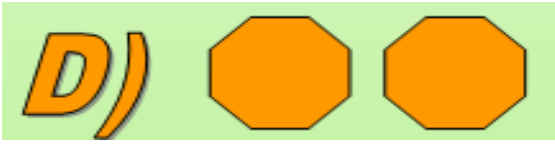

3-Noktalı yere hangi örüntü gelmelidir?

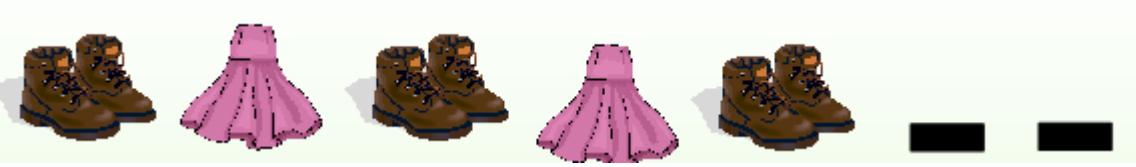

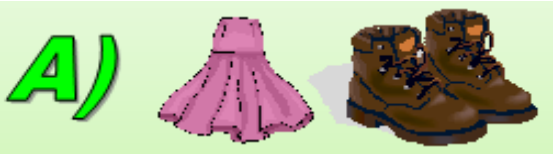

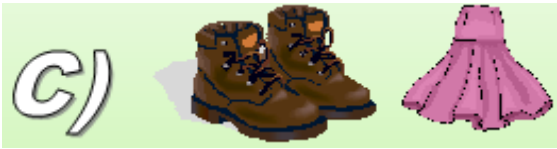

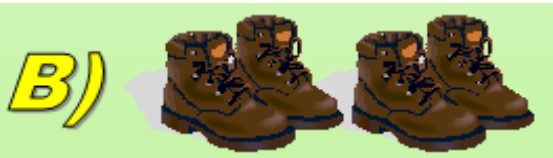

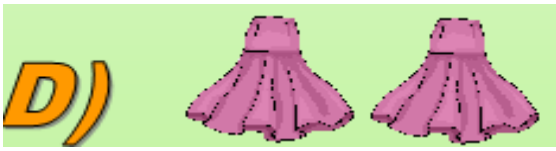

4-

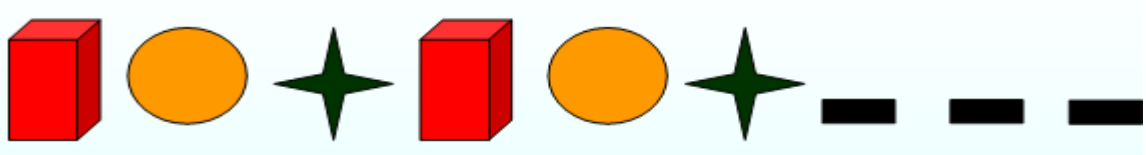

Noktalı yere hangi örüntü gelmelidir?

A) 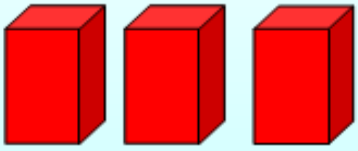

C) 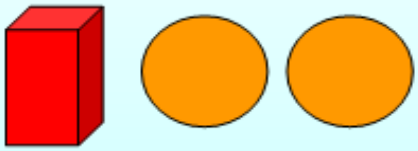

C) 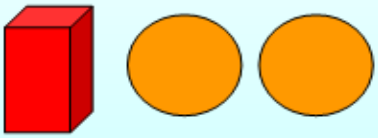

D) 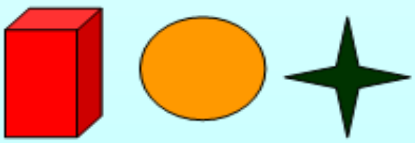

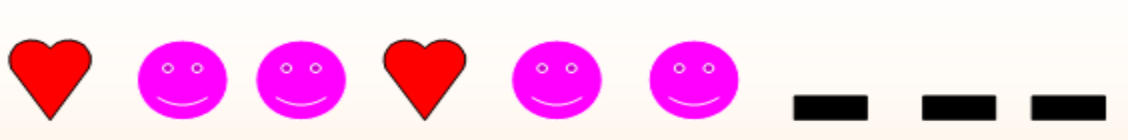

5-Noktalı yere hangi örüntü gelmelidir?

A) 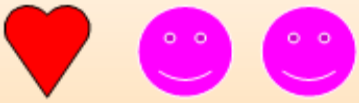

C) 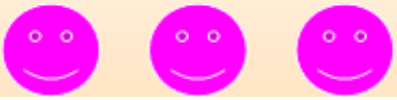

B) 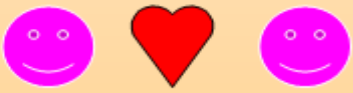

D) 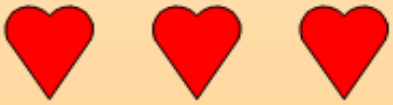

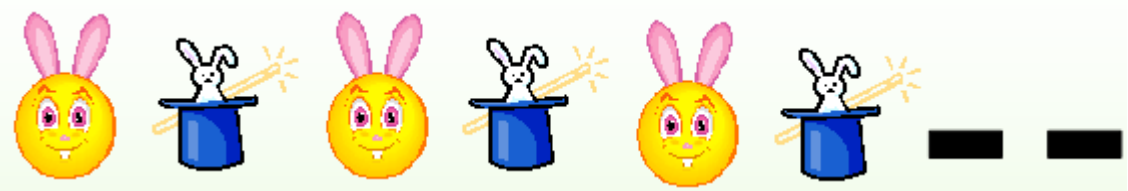

6-Noktalı yere hangi örüntü gelmelidir?

A) 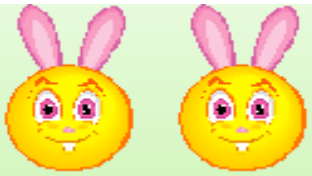

C) 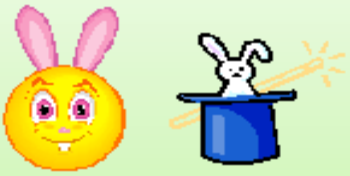

B) 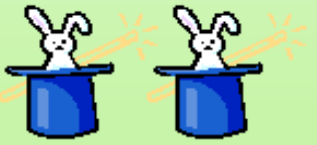

D) 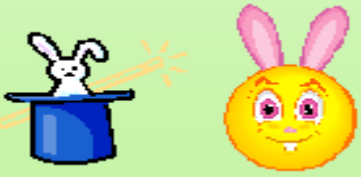

CEREN ALUR

ÖRÜNTÜLER - 2 CEVAP ANAHTARI

1-

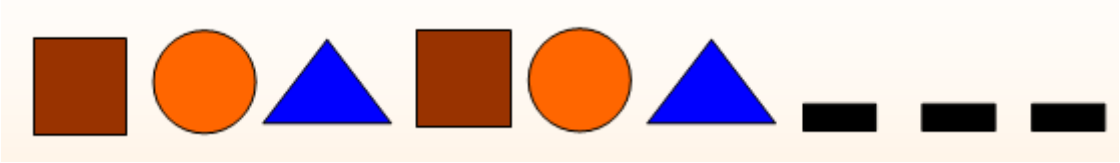

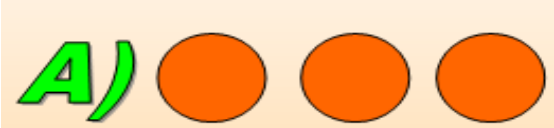

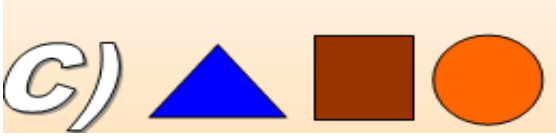

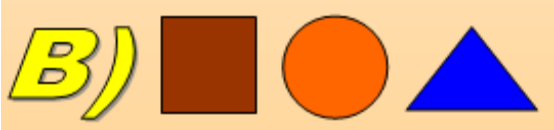

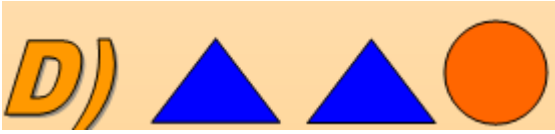

Noktalı yere hangi örüntü gelmelidir? CEVAP- B

2-

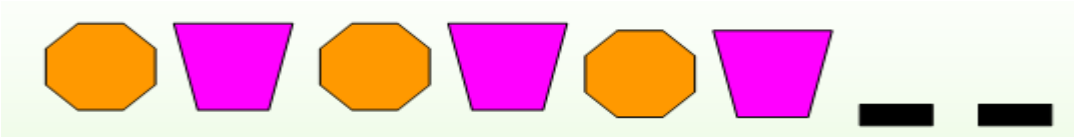

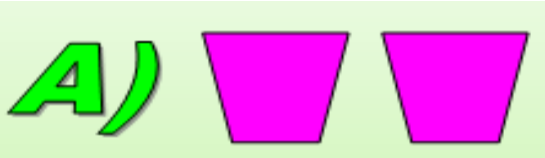

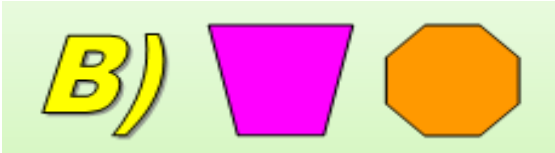

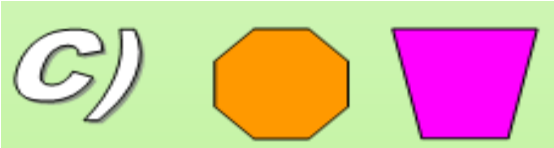

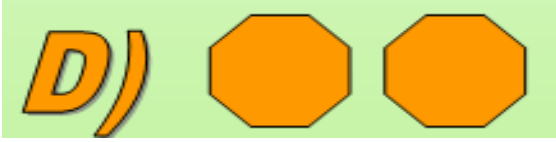

Noktalı yere hangi örüntü gelmelidir? CEVAP- C

3-

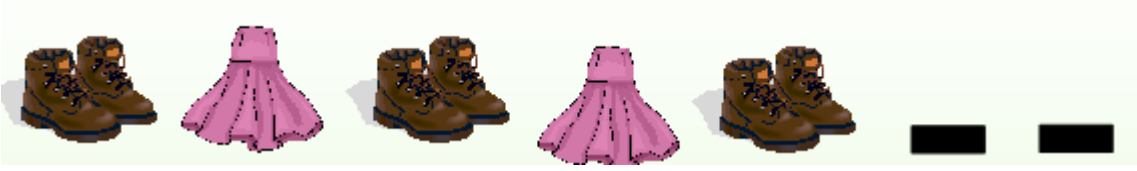

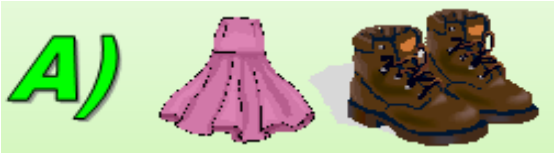

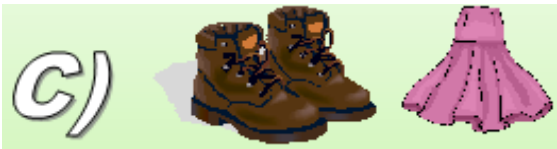

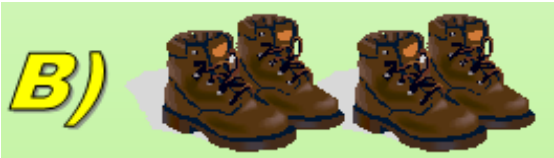

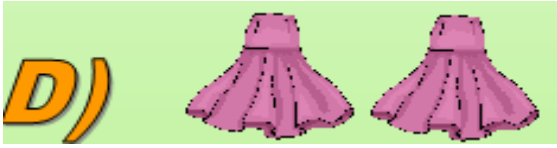

Noktalı yere hangi örüntü gelmelidir? CEVAP -A

4-

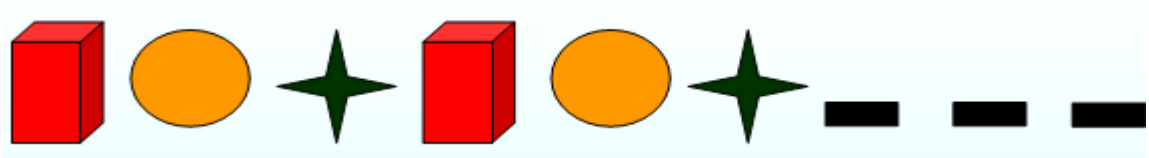

Noktalı yere hangi örüntü gelmelidir? CEVAP- D

A) 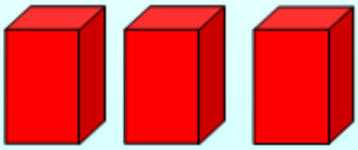

C) 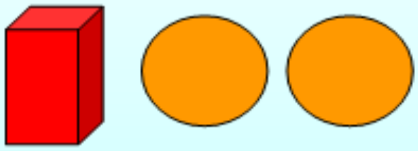

C) 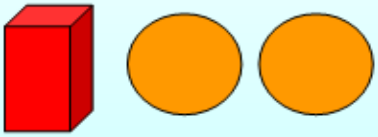

D) 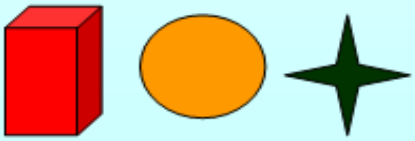

5-

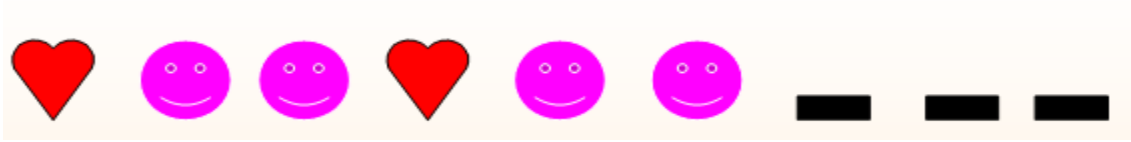

Noktalı yere hangi örüntü gelmelidir? CEVAP- A

A) 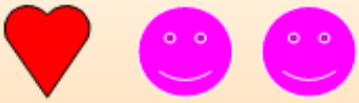

C) 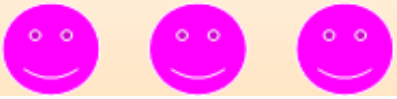

B) 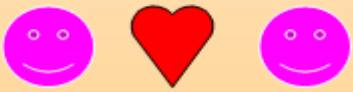

D) 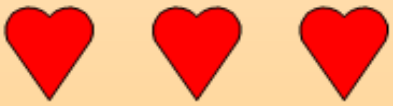

6-

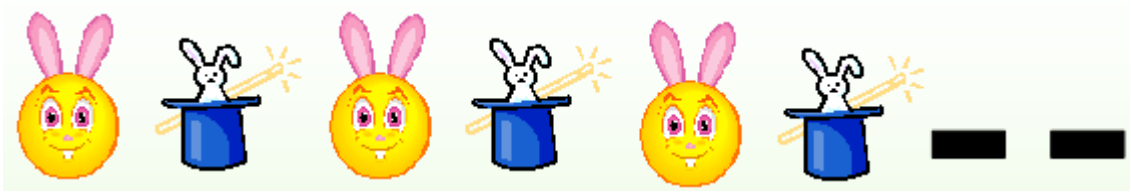

Noktalı yere hangi örüntü gelmelidir? CEVAP- C

A) 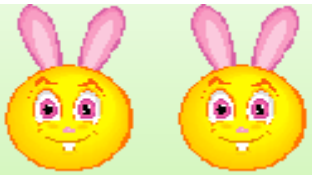

C) 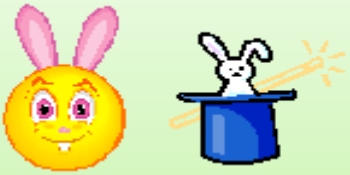

B) 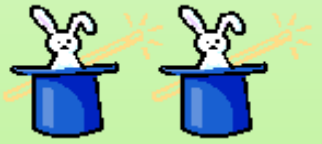

D) 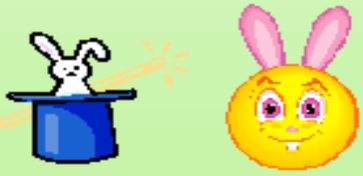

CEREN ALUR